NAME : SECTION : ROLL No.

As Many As

Draw lines to show that each group has equal number of objects. One has been done for you.

1

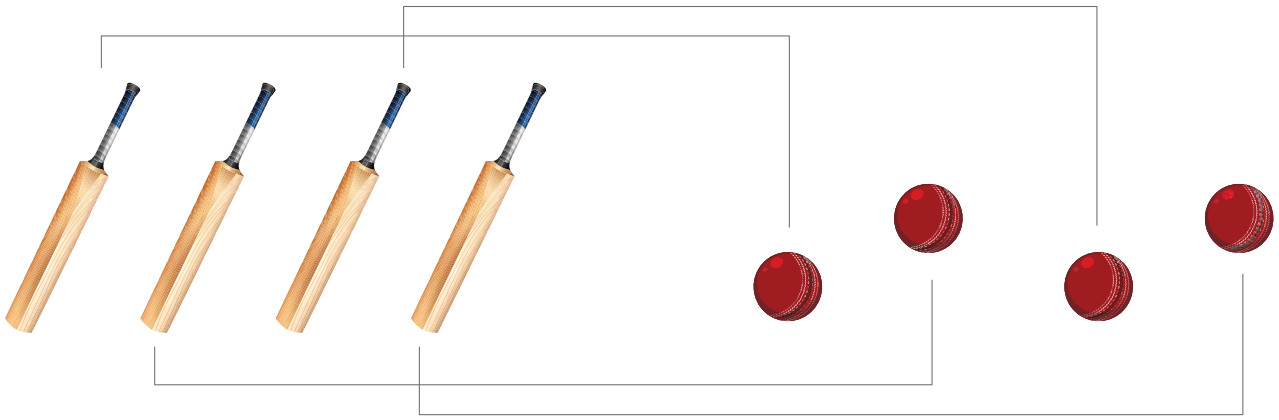

2

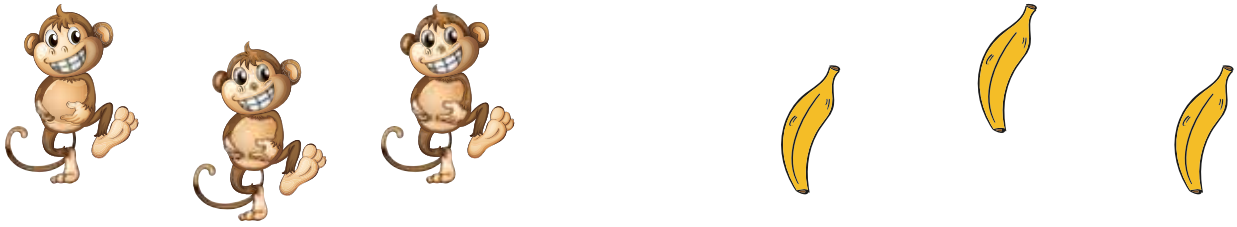

3

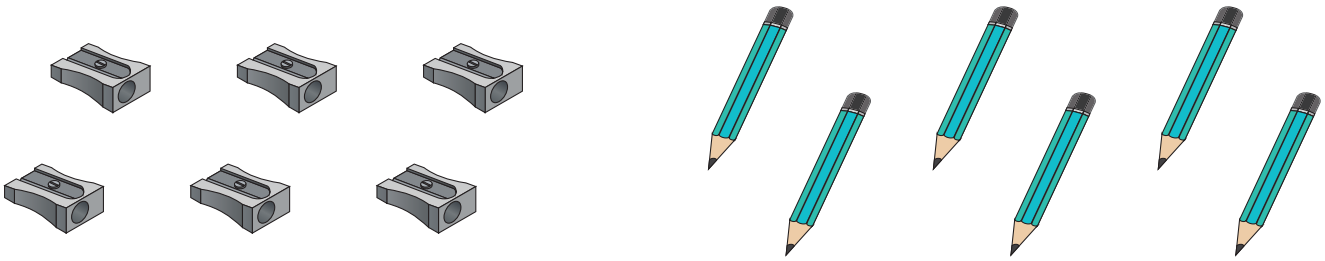

4

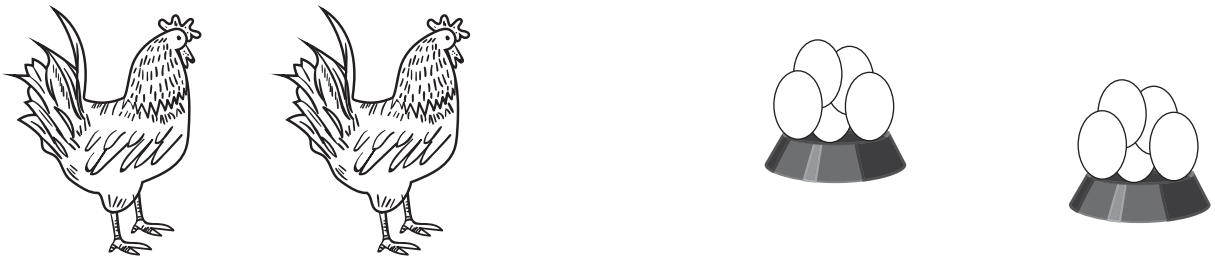

5

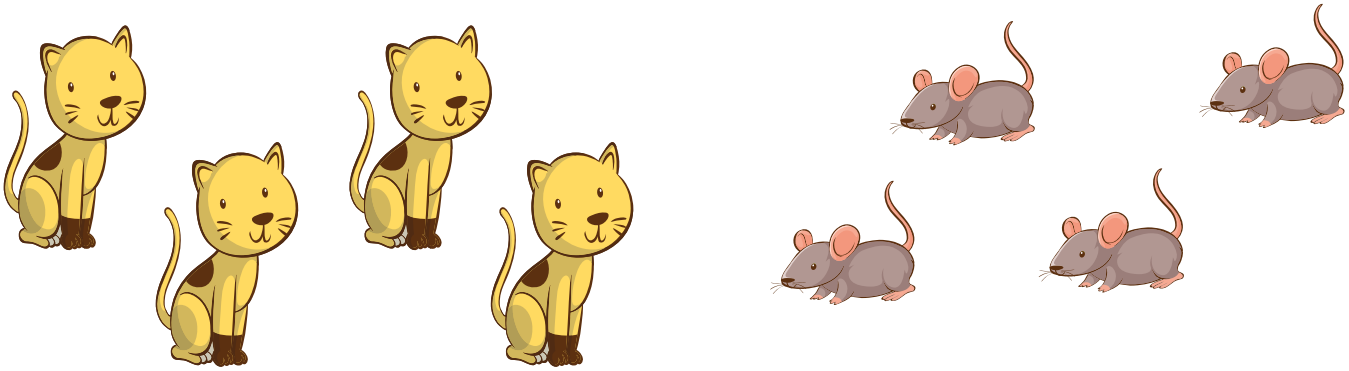

NAME : SECTION : ROLL No.

As Many As

Count and match.

Column I

(a)

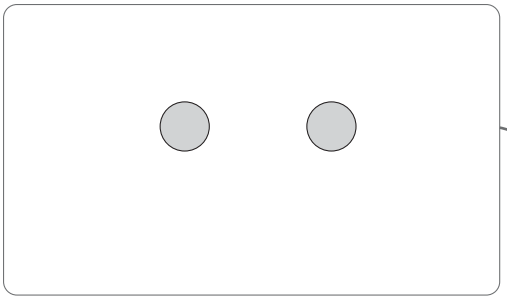

(b)

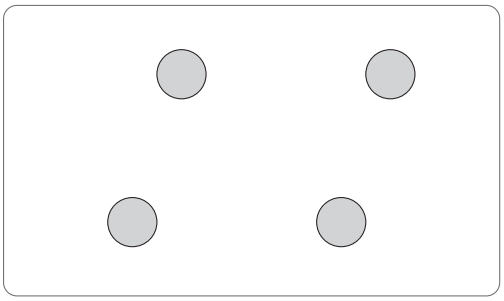

(c)

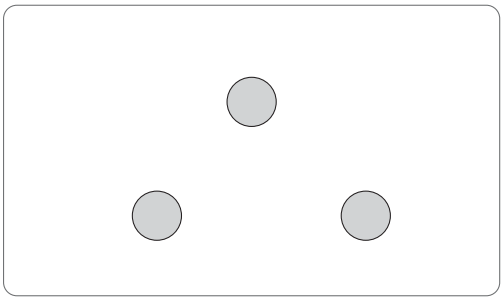

(d)

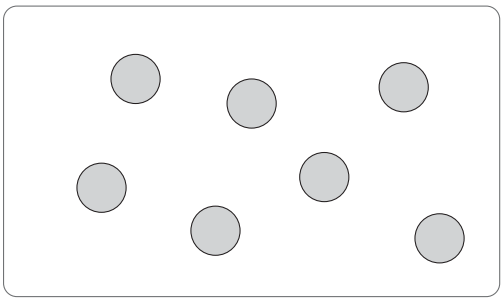

(e)

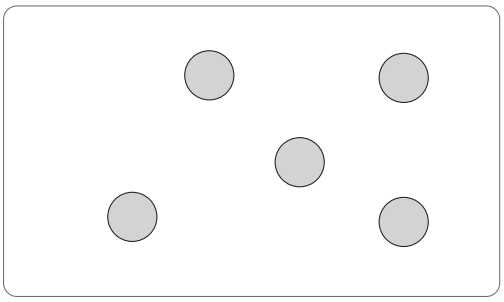

Column II

(1)

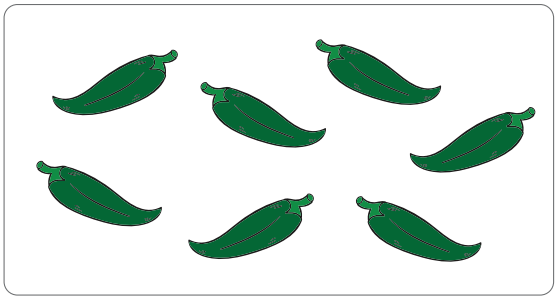

(2)

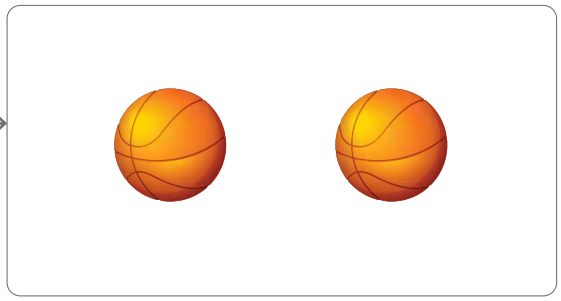

(3)

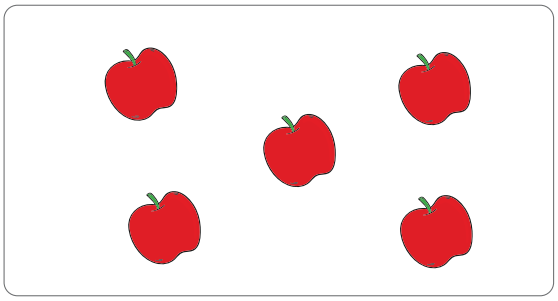

(4)

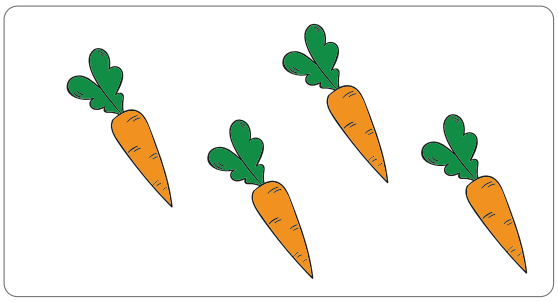

(5)

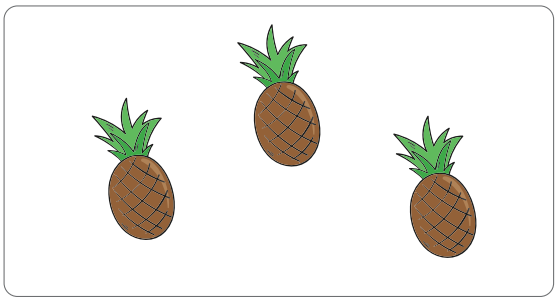

NAME : SECTION : ROLL No.

As Many As

Count and match.

Column I

(a)

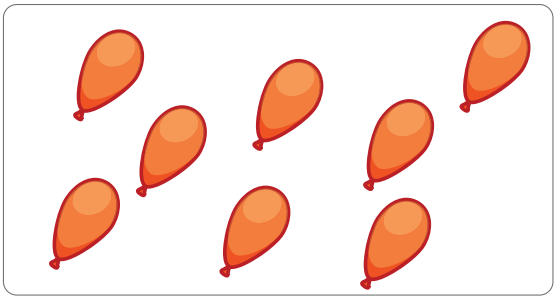

(b)

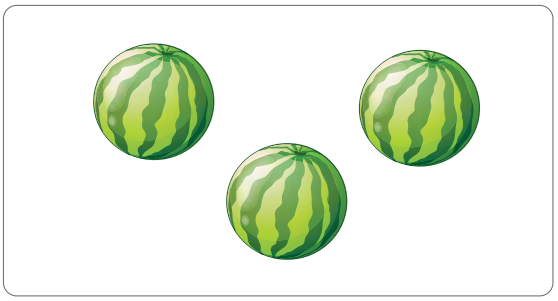

(c)

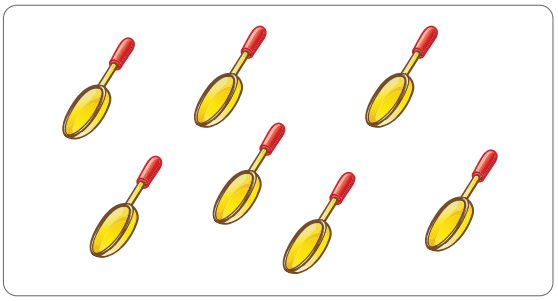

(d)

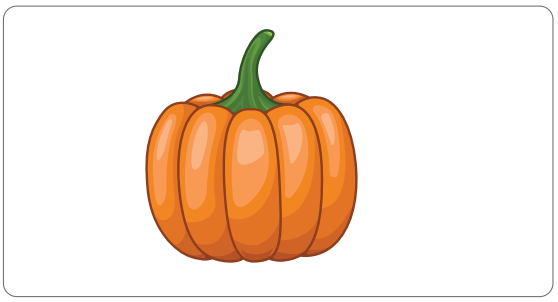

(e)

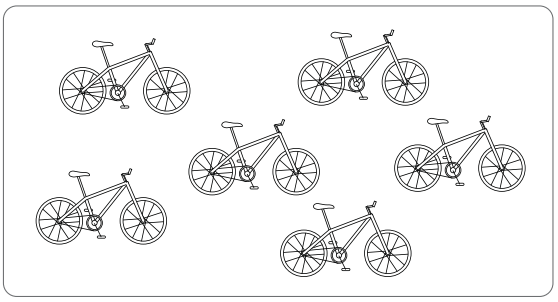

Column II

(1)

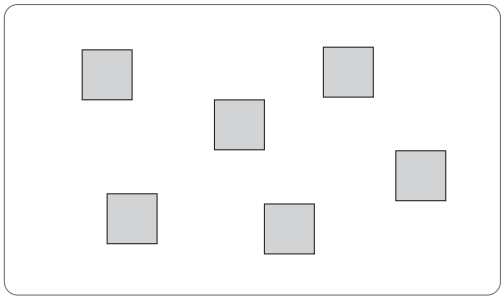

(2)

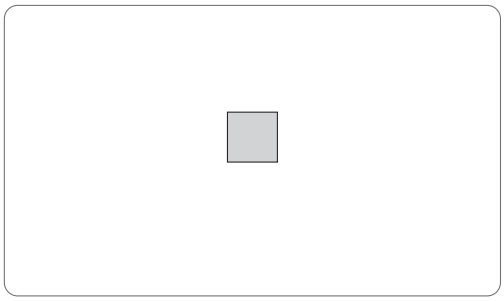

(3)

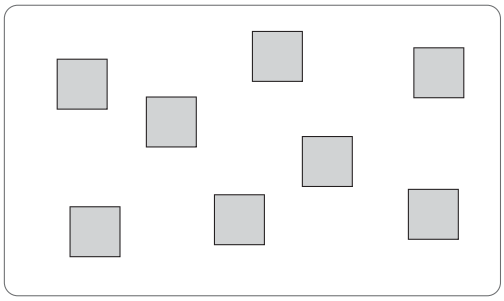

(4)

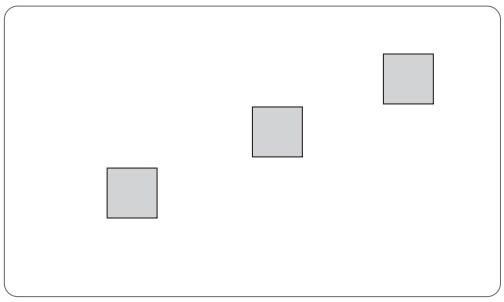

(5)

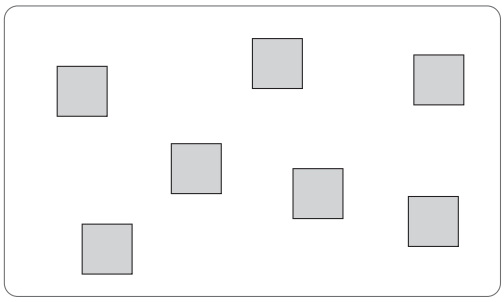

NAME : SECTION : ROLL No.

More or Less

Count the objects and tick (✓) more and cross (×) less objects. One has been done for you.

1

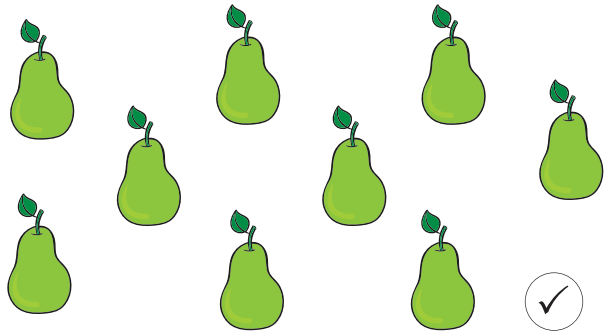

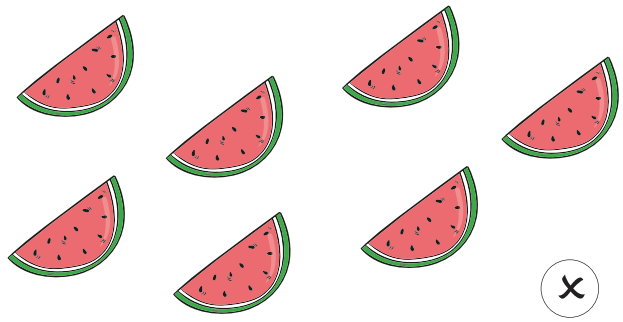

2

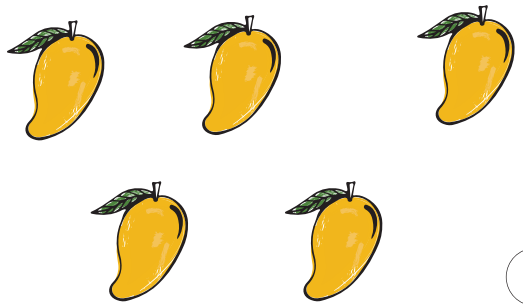

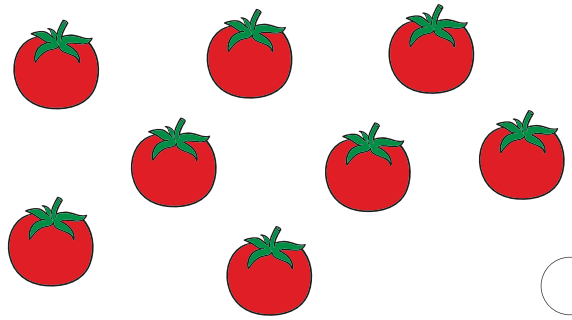

3

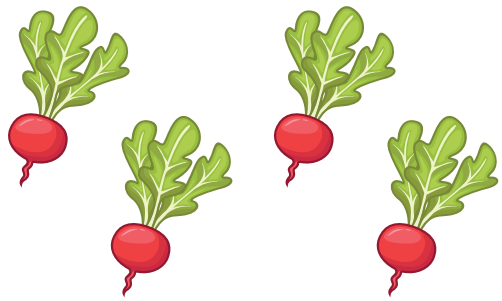

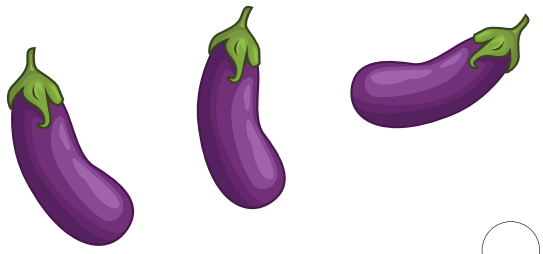

4

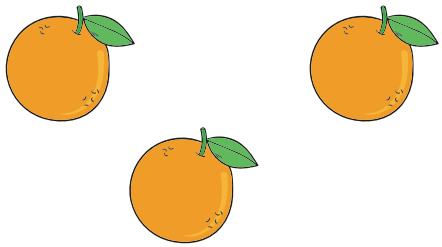

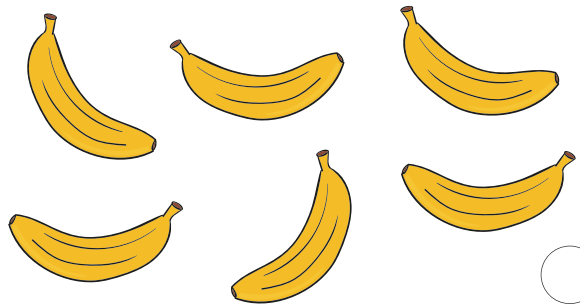

5

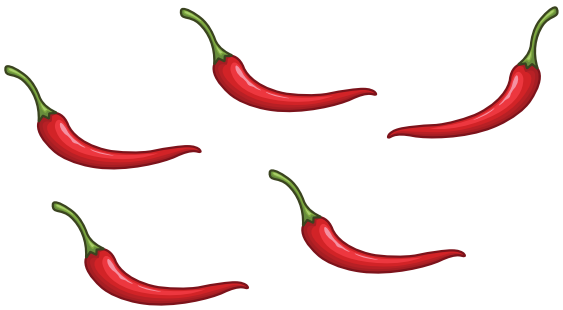

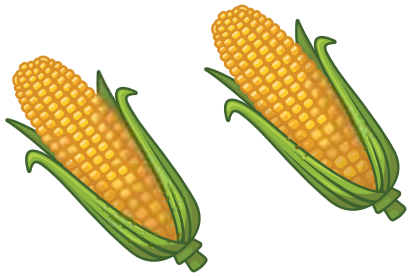

NAME : SECTION : ROLL No.

More or Less

Count the objects and tick (✓) more and cross (×) less objects.

1

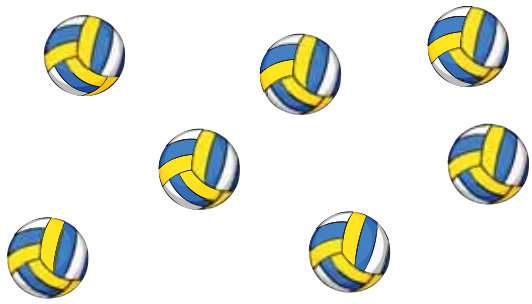

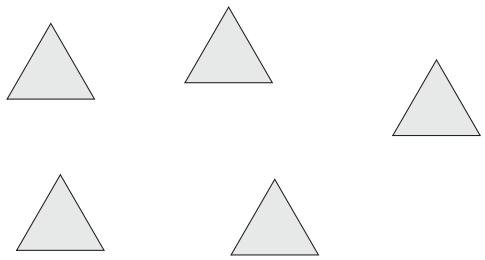

2

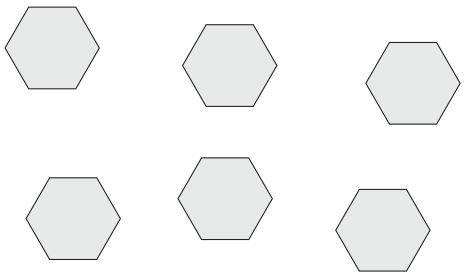

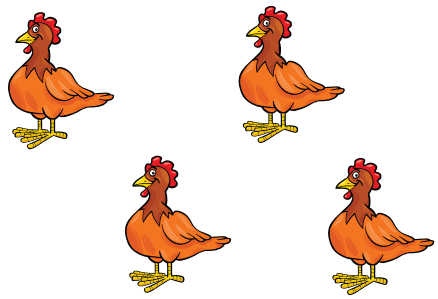

3

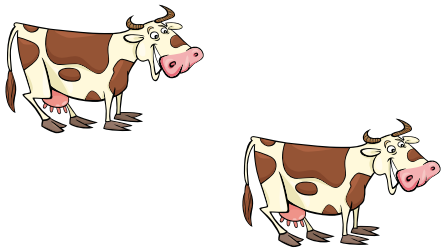

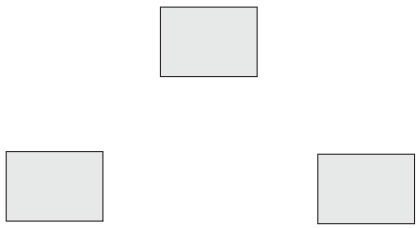

4

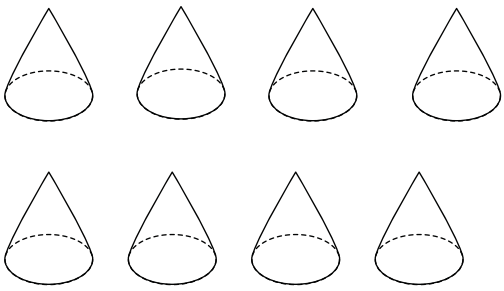

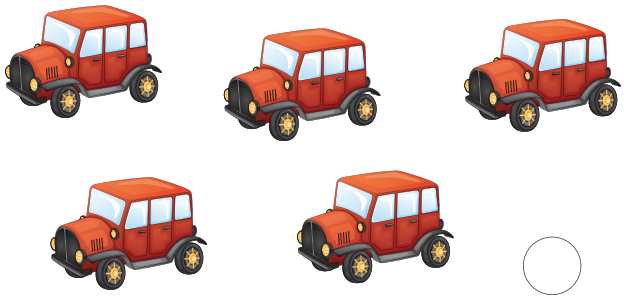

5

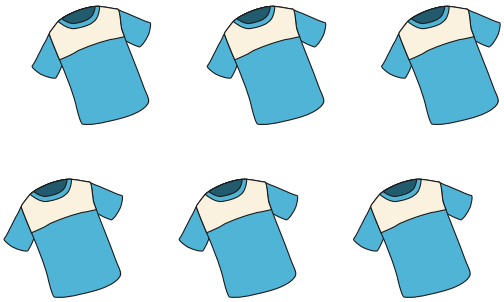

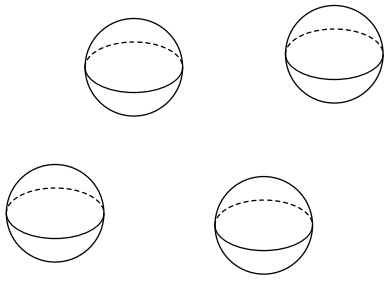

NAME : SECTION : ROLL No.

More or Less

Count the objects and tick (✓) more and cross (×) less objects.

1

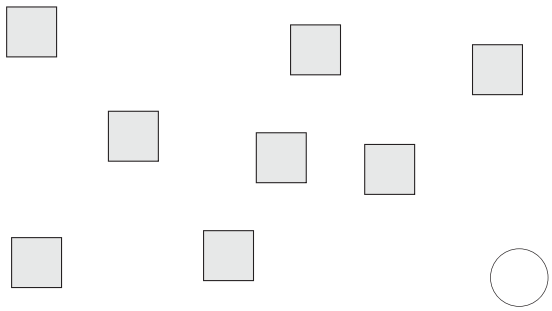

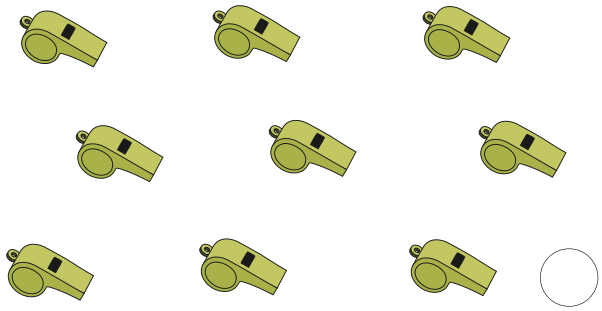

2

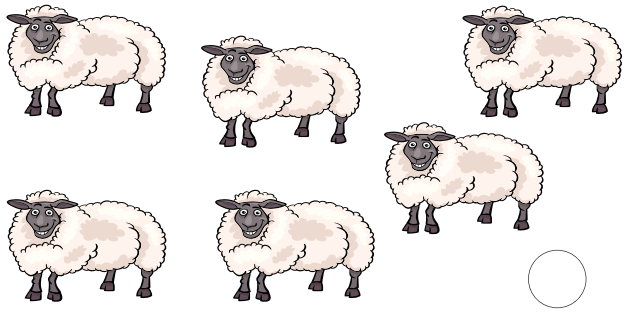

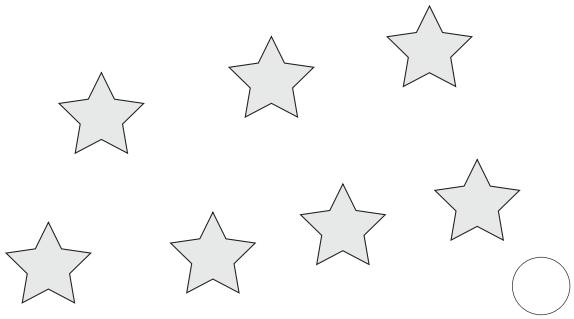

3

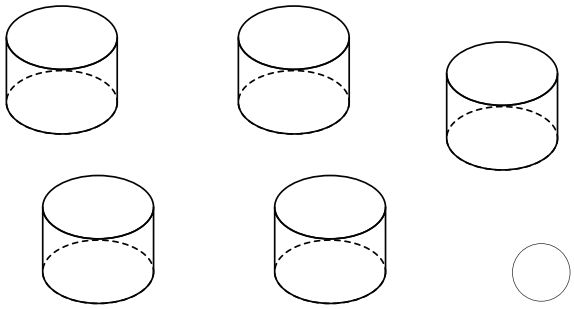

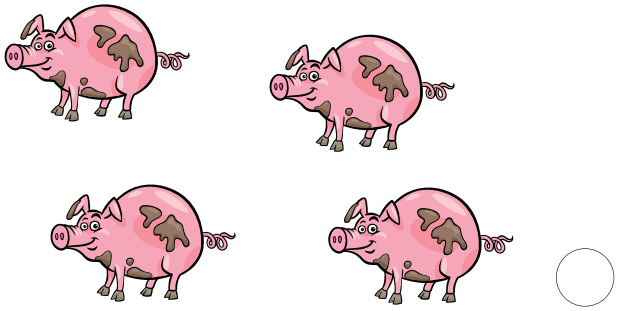

4

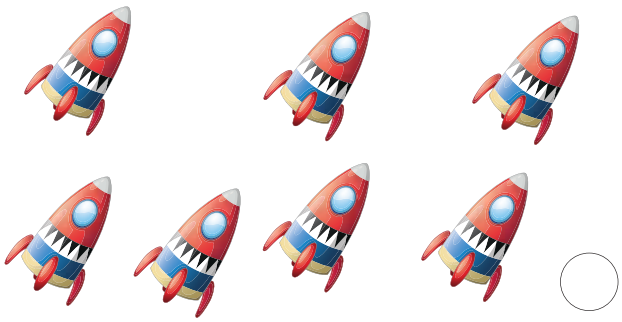

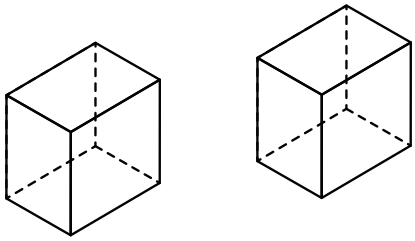

5

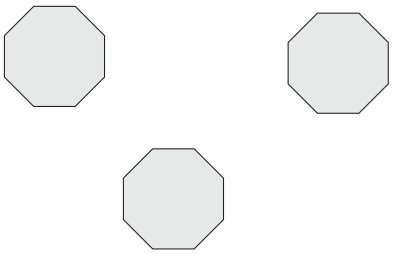

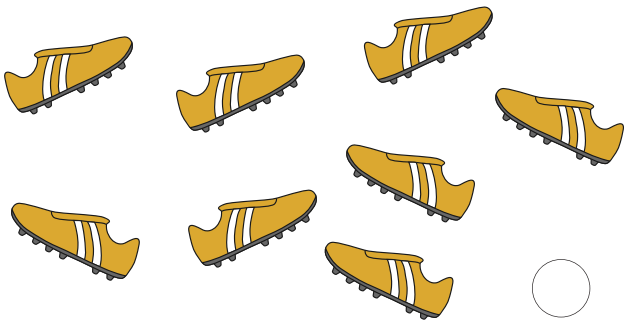

NAME : SECTION : ROLL No.

Make Group of

Make the group of objects according to the number given below. One has been done for you.

1

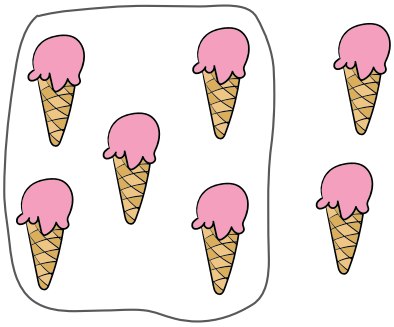

5 Icecreams

2

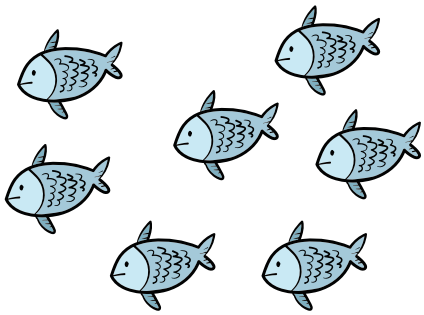

6 Fishes

3

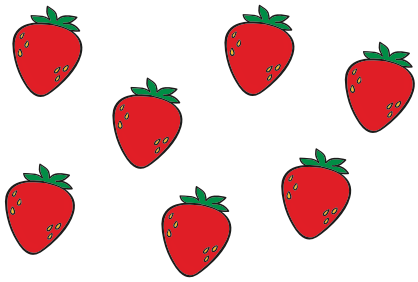

7 Strawberries

4

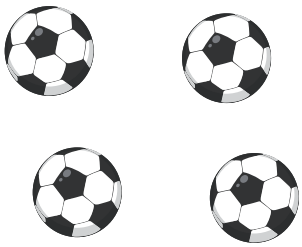

3 Footballs

5

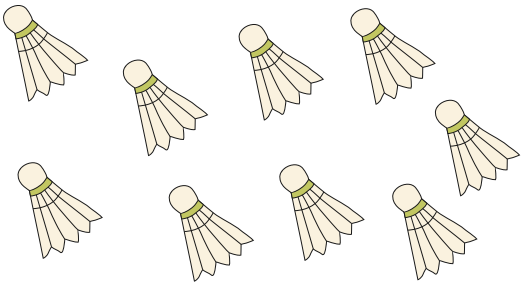

8 Cocks

6

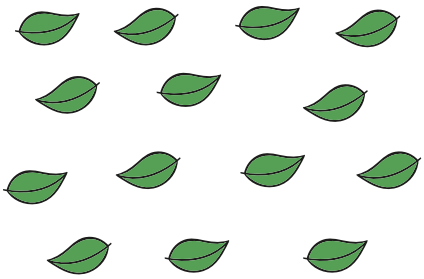

9 Leaves

7

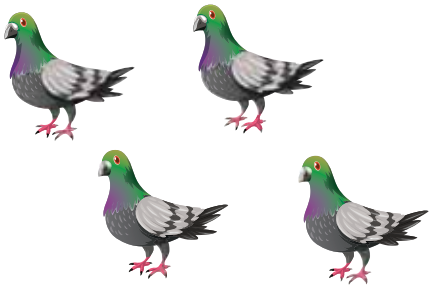

2 Pigeons

8

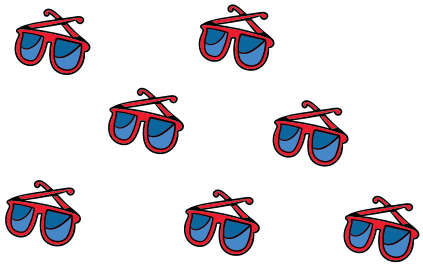

4 Spectacles

NAME : SECTION : ROLL No.

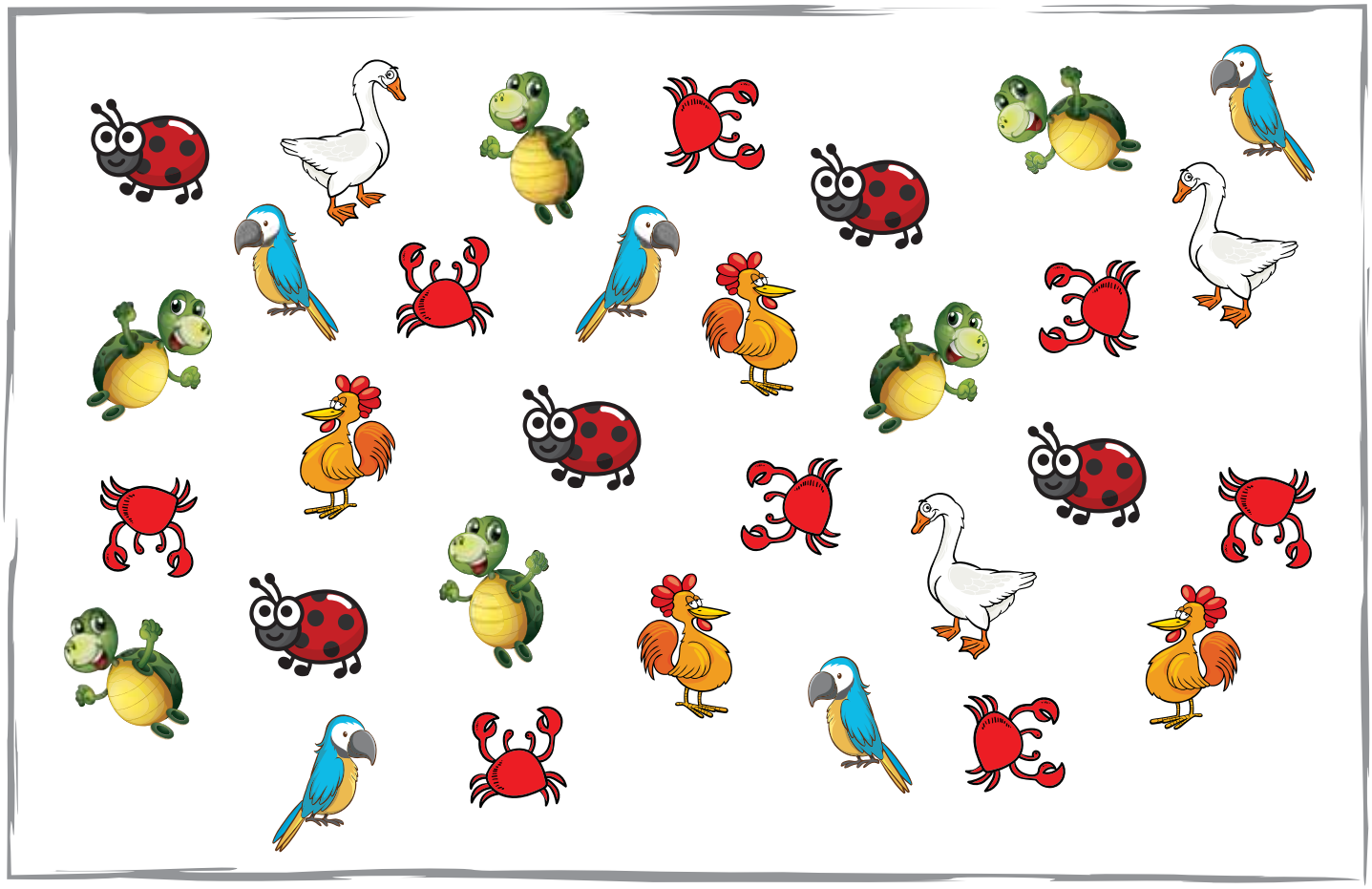

1 Count and write the number of each.

(a) 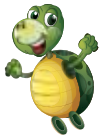 = ◯

(b) 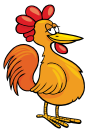 = ◯

(c) 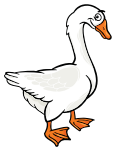 = ◯

(d) 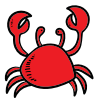 = ◯

(e) 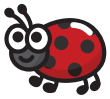 = ◯

(f) 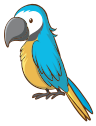 = ◯

2 How many ballons in the hand ?

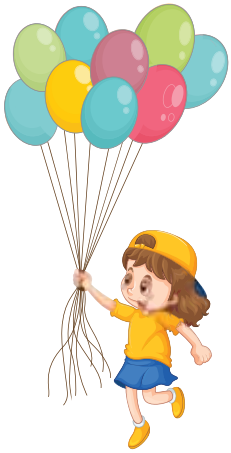

◯ Balloons

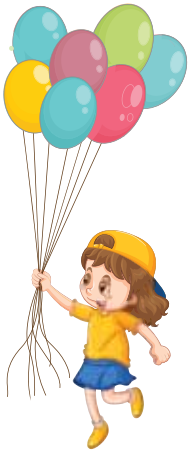

◯ Balloons

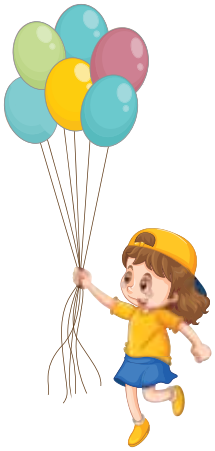

◯ Balloons

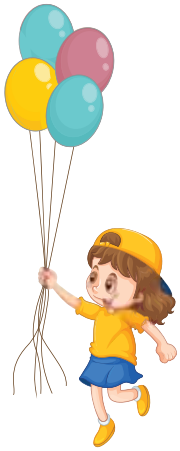

◯ Balloons

NAME : SECTION : ROLL No.

Join in order 1 to 9.

1

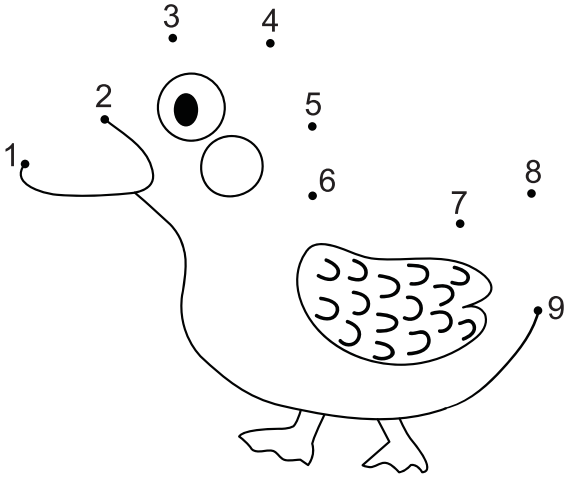

2

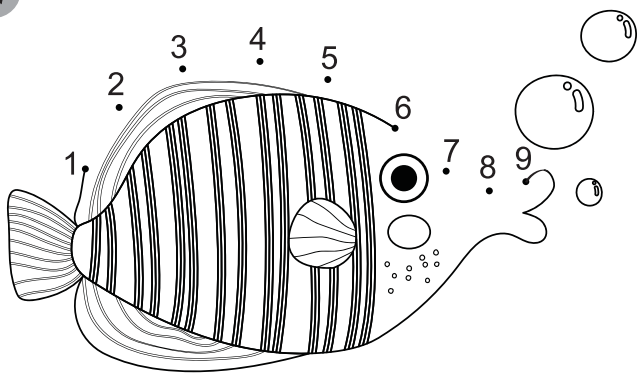

3

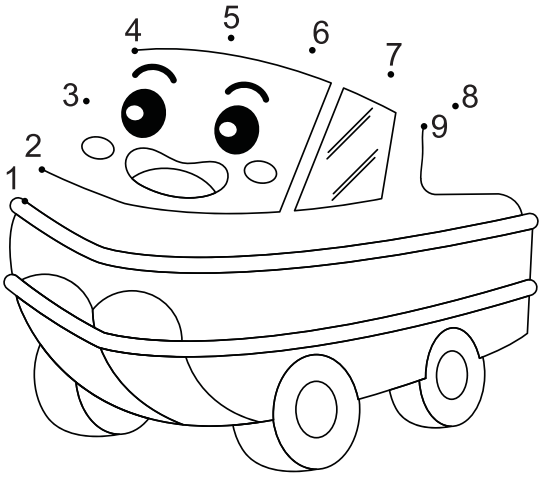

4

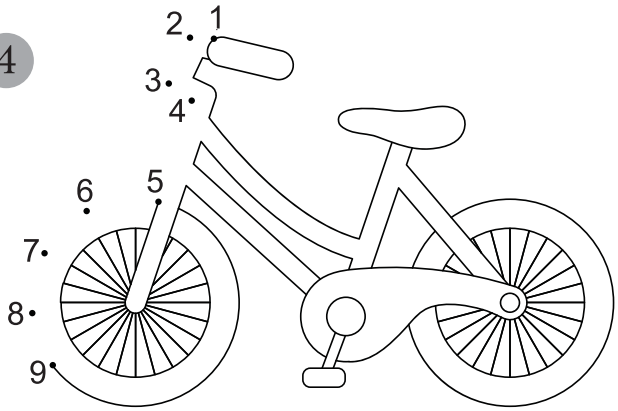

Write the missing number.

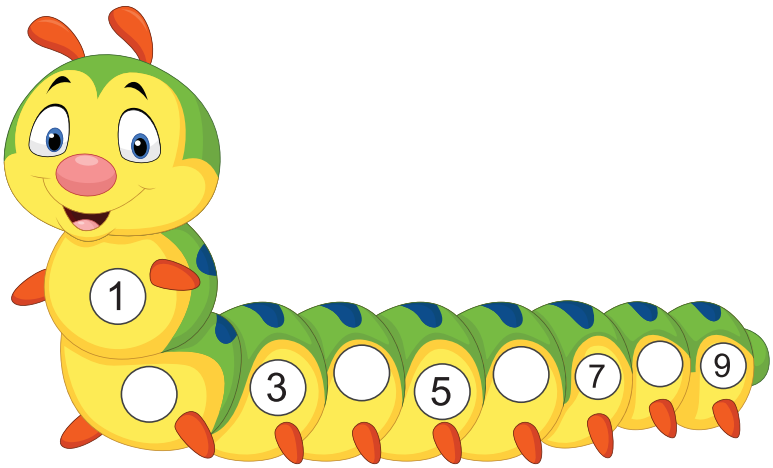

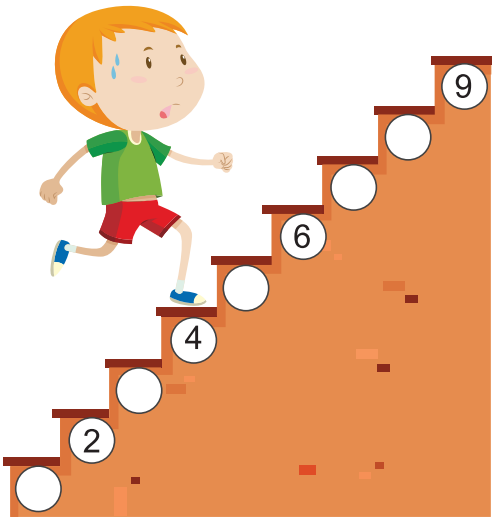

NAME : SECTION : ROLL No.

1 Count and write the number of fishes in the fish pot.

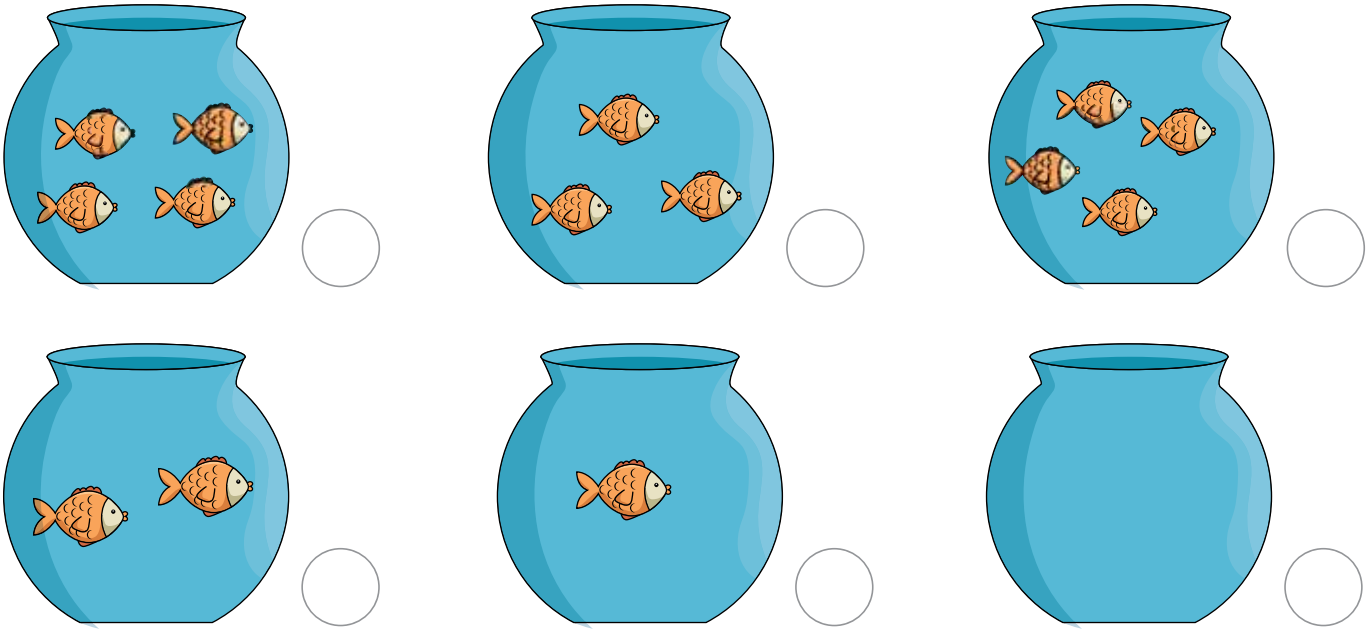

2 Count and write the number of birds on the branch.

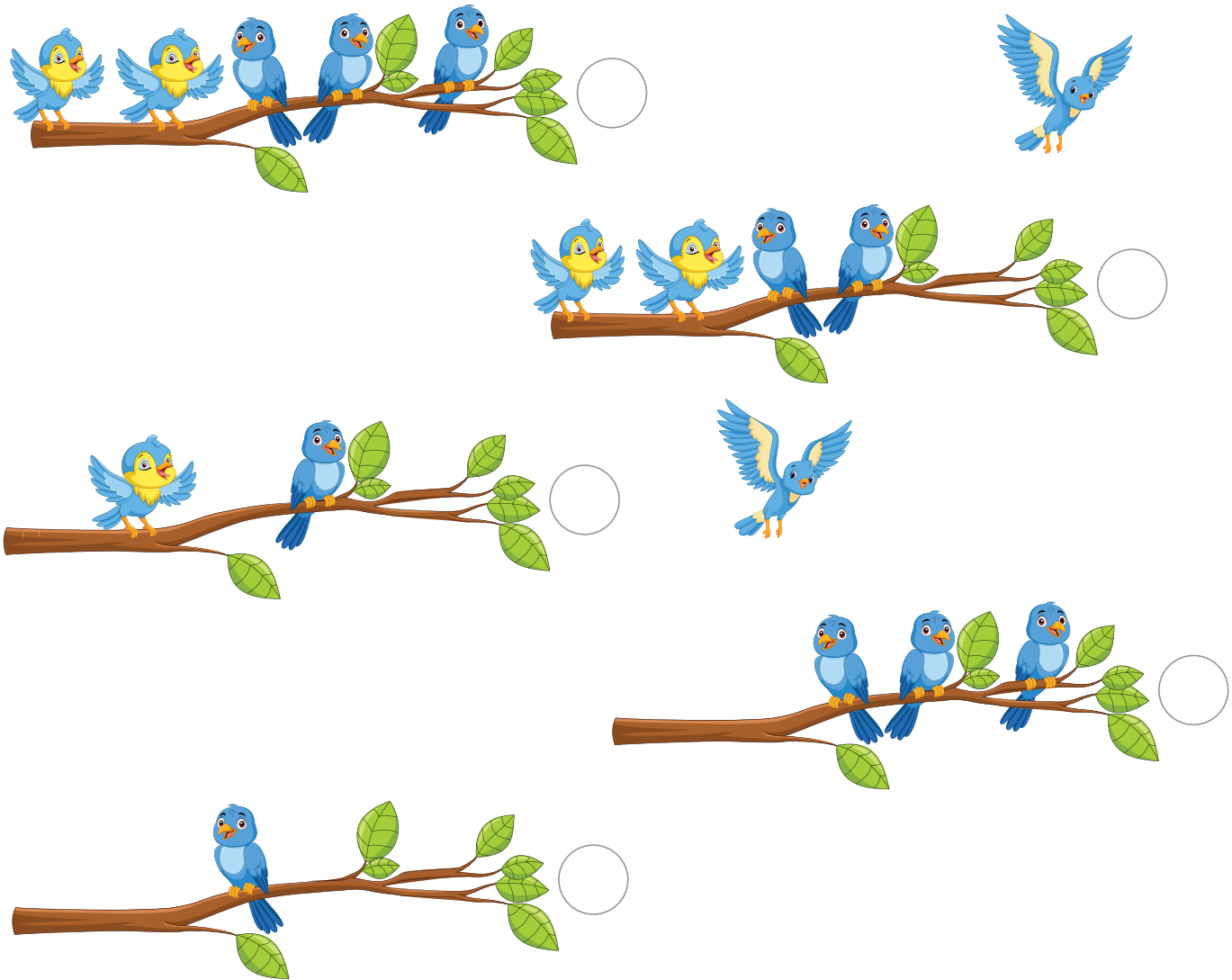

NAME : SECTION : ROLL No.

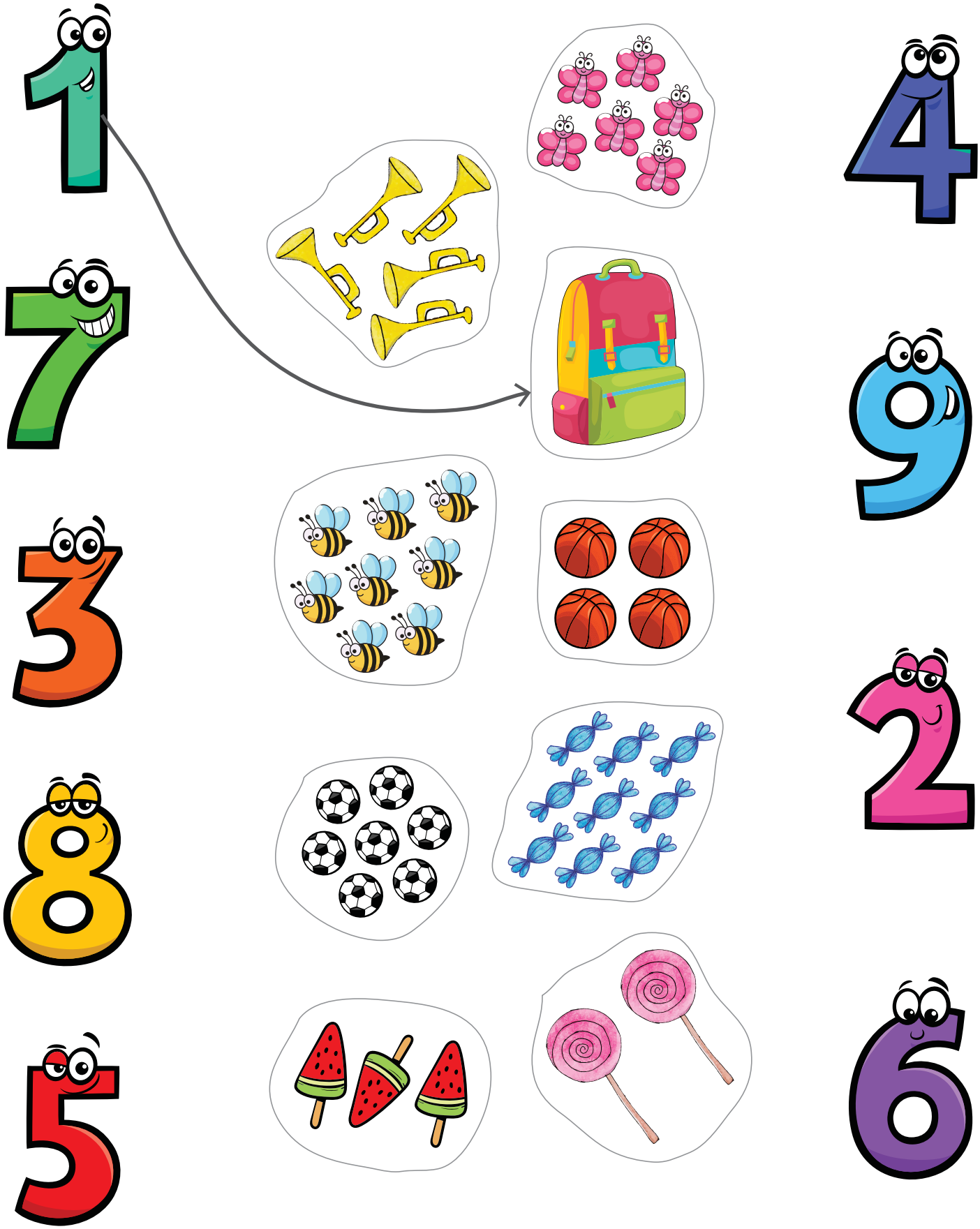

1 Count the things and draw a line to join the correct number. One has been done for you.

NAME : SECTION : ROLL No.

Colour the pictures according to the given numbers.

1

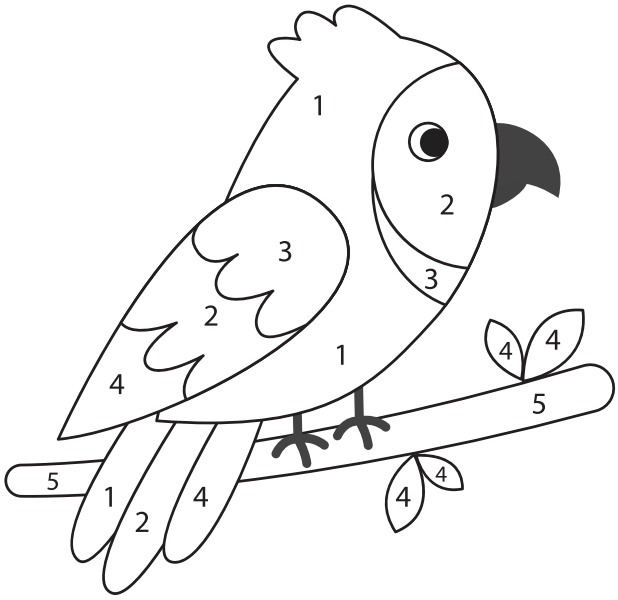

1 - 2 - 3 -

4 - 5 -

2

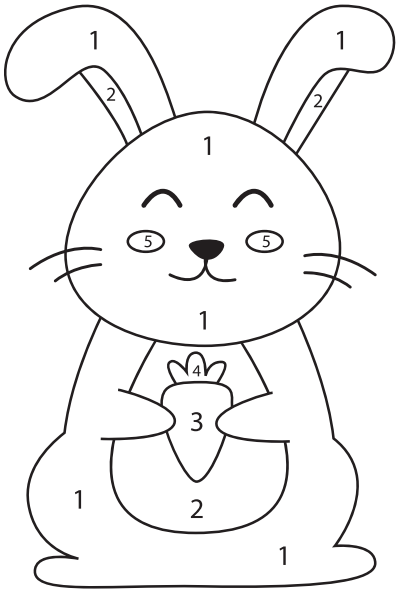

1 - 2 - 3 -

4 - 5 -

3

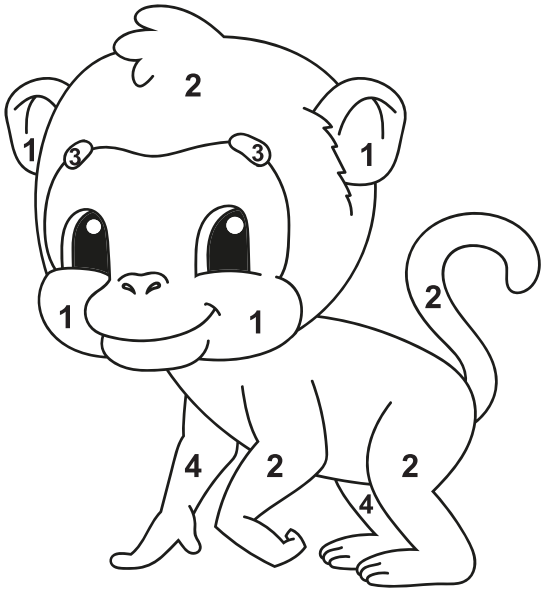

1 - 2 - 3 -

4 -

4

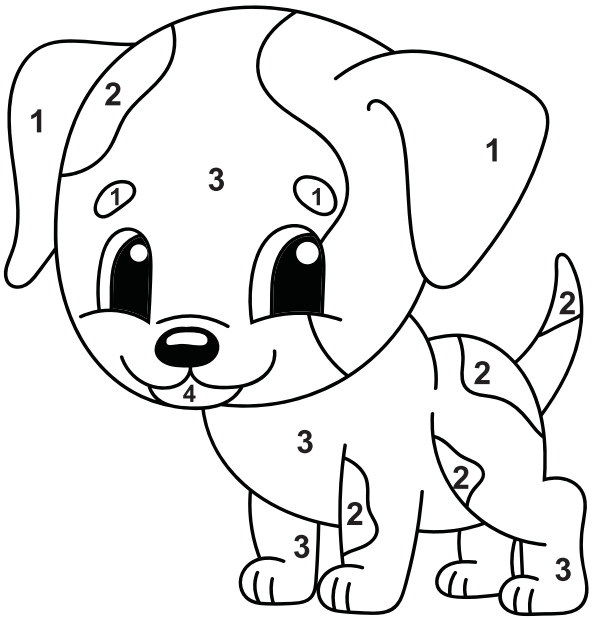

1 - 2 - 3 -

4 -